Memory Retrieval Warm up! – Area of Study 1 & 2

- How can you tell the difference between the orchestra in the following periods?:
  - Baroque
  - Classical
  - Romantic

GCSE Revision!
Area of Study 1

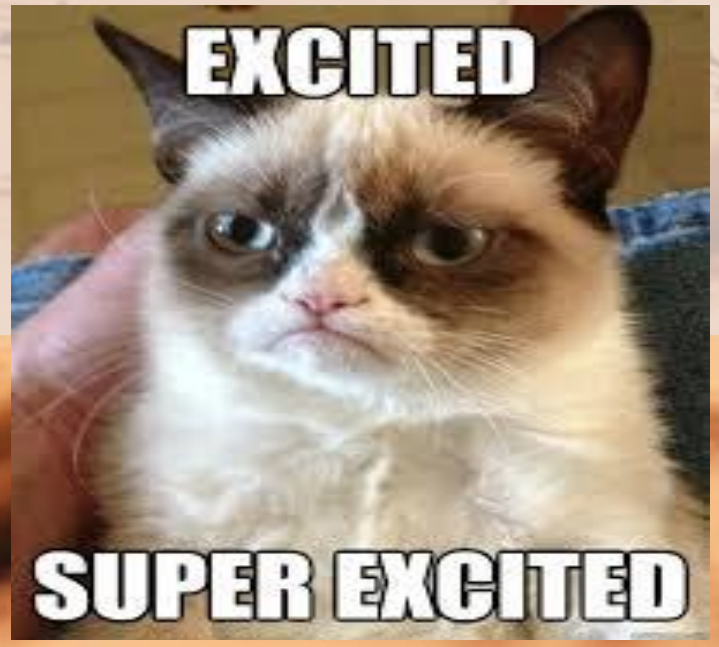

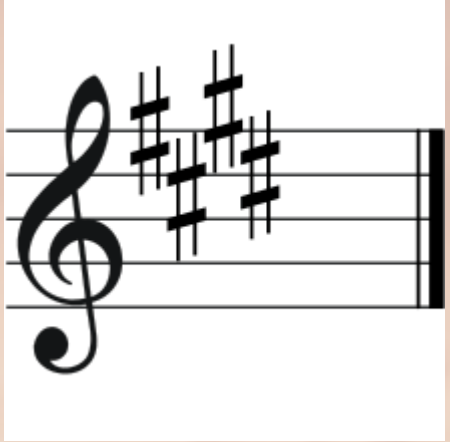

Question:

Which Major/Minor Key Signature is this?

Answer:

E Major/C# Minor

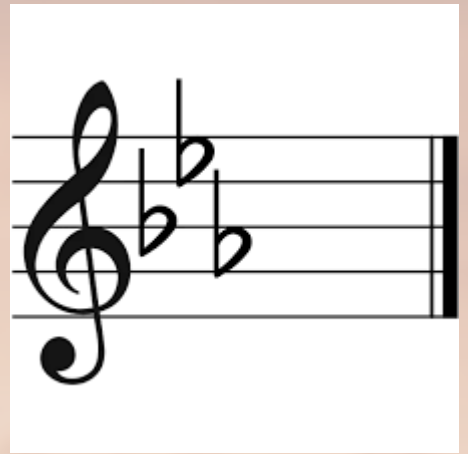

Question:

Which Major/Minor Key Signature is this?

Answer:

Eb Major/C Minor

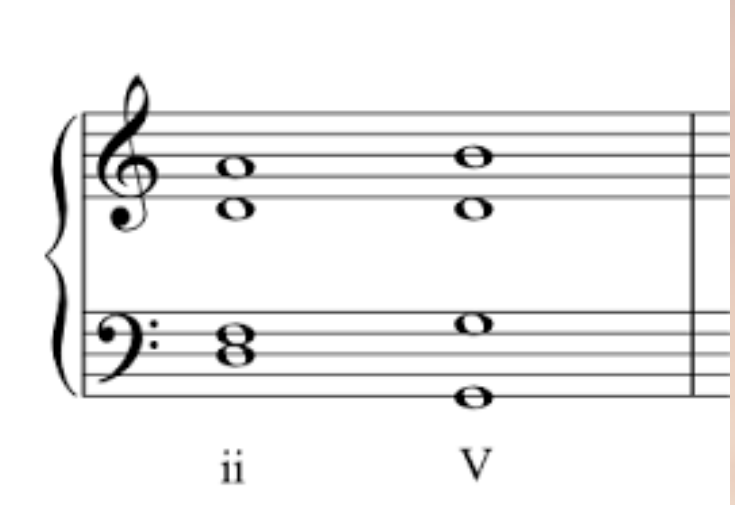

Question:

Which Cadence is this?

Answer:

Imperfect (i.e. any cadence that ends on Chord V = unfinished!)

Question:

Give the letters for the following Structures:

Binary, Ternary, Rondo, Theme and Variations, Strophic

Answer:

AB ABA ABACA AA1A2A3… AAA

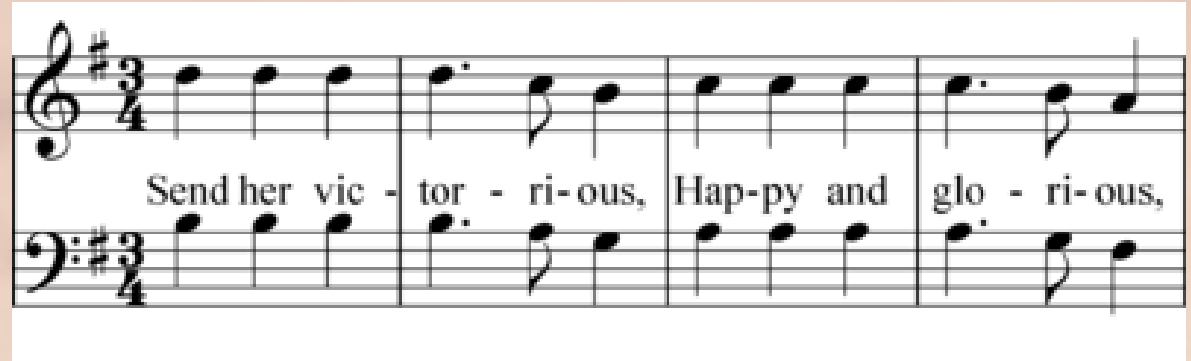

Question:

What is this musical device called?

Answer:

Melodic Sequence

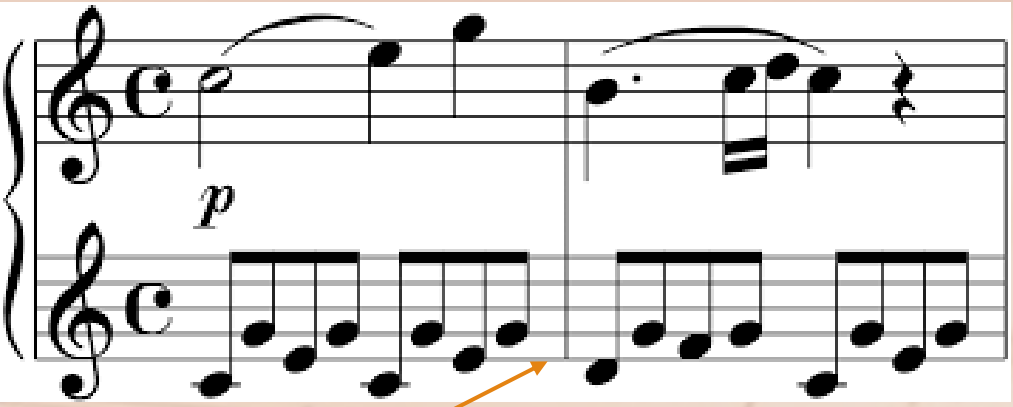

Question:

What is this musical device called?

Answer:

Alberti Bass

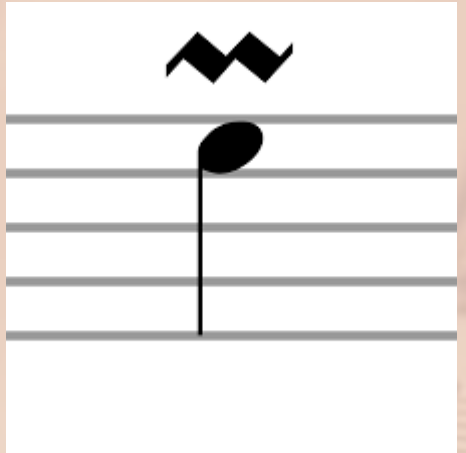

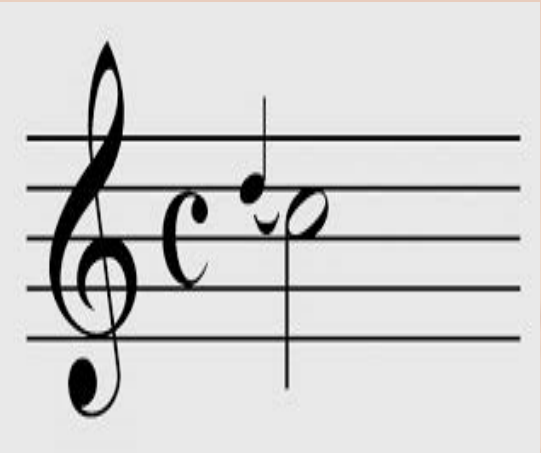

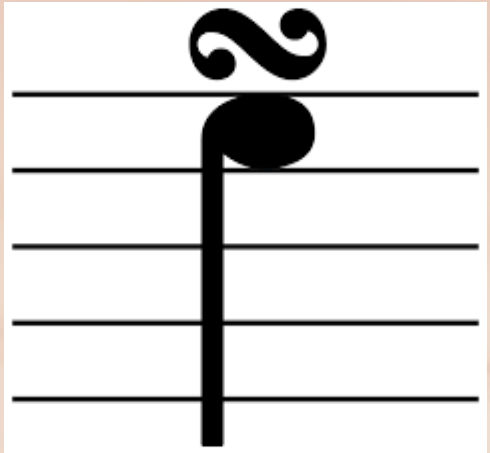

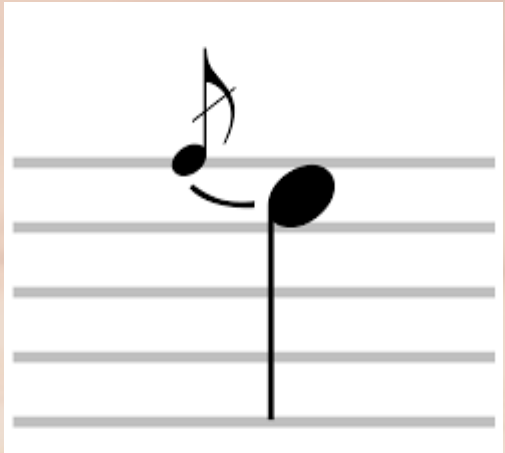

Question:

Name the 4 ornaments below

Answer:

Mordent Appoggiatura Turn Acciaccatura

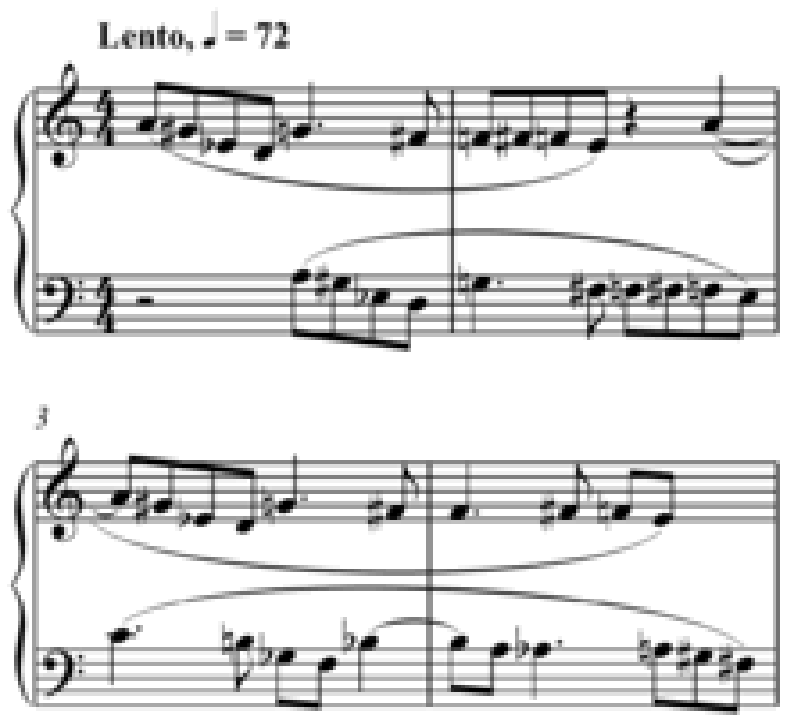

Question:

What textural device is shown here?

Overall what type of texture does it create?

Answer:

Imitation = Polyphonic/Contrapuntal

Question:

Name the following rhythmic devices and explain how they work:

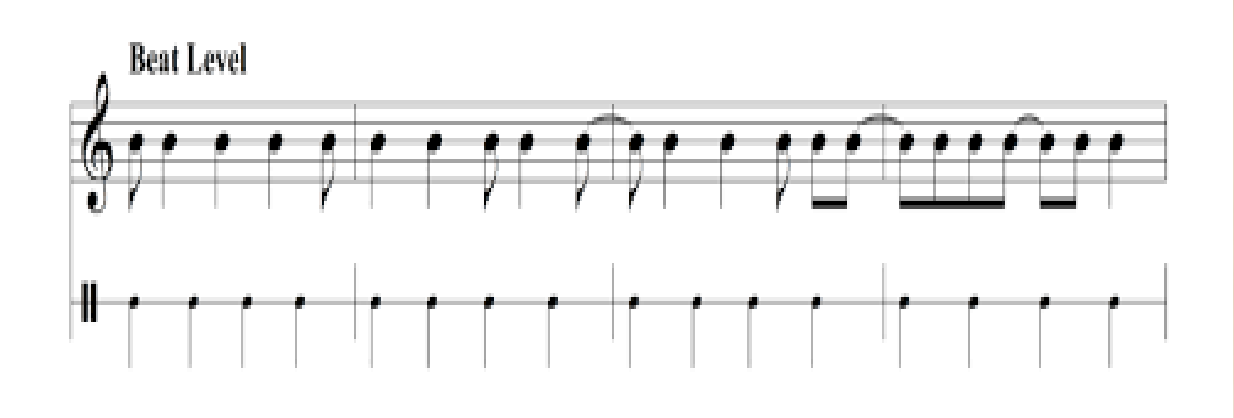

Syncopation

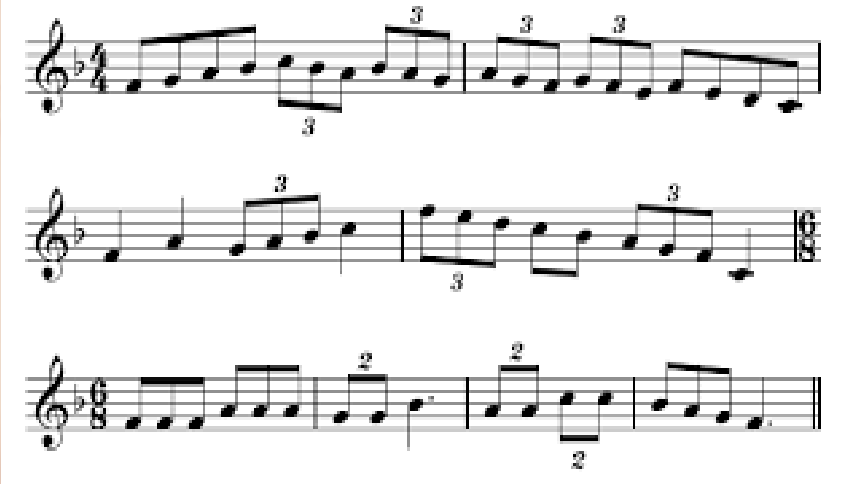

Triplets/Duplets